Can you identify the Equipment?

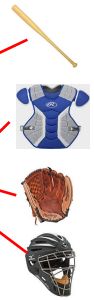

Draw a line to match each picture to its name.

Catcher's mask

Baseball glove

Baseball Bat

Catcher's chest protector

How is your overall general knowledge of baseball?

1. How many innings are in a standard MLB game? 9
2. How many outs in each half inning? 3 OUTS
3. What is a full count? 3 BALLS & 2 STRIKES
4. What is a grand slam? A HOMERUN HIT WITH BASES LOADED.
5. How many balls does it take to walk a batter? 4
6. What do you call a batted ball popped into the air off the batter's bat? POPUP
7. What is a sacrifice fly? THE BATTER HITS A POPUP IN THE OUTFIELD TO ALLOW A RUN TO SCORE
8. How many games does a team play in the regular MLB season? 162

Fill in the missing words to the song: Take Me Out to the Ball Game

Take me out to the BALL game. Take me out with the CROWD. Buy me some PEANUTS and cracker jack. I don't CARE if I never get BACK. Let me ROOT, ROOT, ROOT, for the home team. If they don't WIN it's a shame. For it's one, two, three STRIKES you're out at the OLD BALL GAME!

Need the answers?

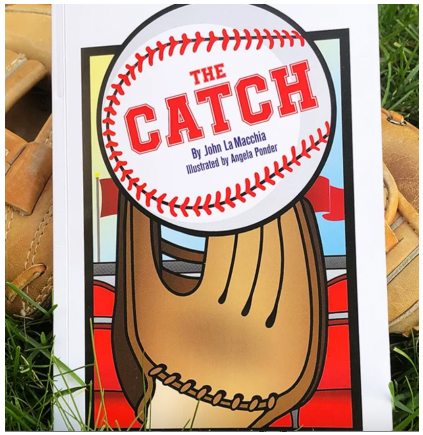

If you are curious for the answers, visit this website to check your answers: https://www.catchadreampublishing.com/

Do You Think You Know Baseball?

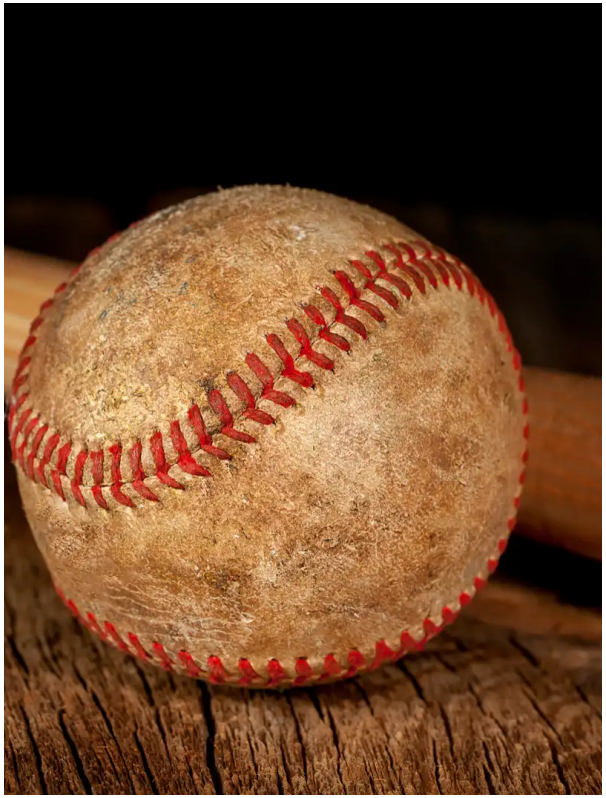

Whether you are an avid fan or someone who has just seen their first game, test your knowledge and understanding of America's favorite pastime!

Can you complete the tasks below on this stadium image?

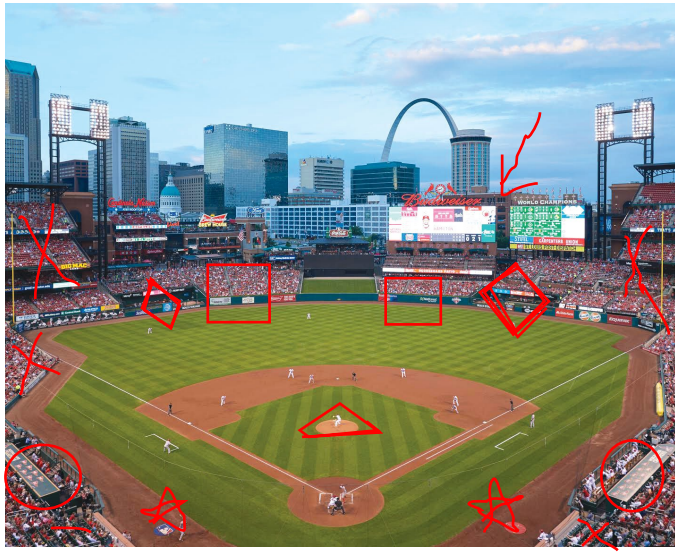

1. **Circle the players' dugouts.**
2. **Place a diamond shape on the bullpens.**
3. **Put a square around the bleachers.**
4. **Place an X on anywhere the fans would sit.**
5. **Draw and arrow to the scoreboard.**
6. **Draw a triangle around the pitcher's mound.**
7. **Draw a star over the batter's box.**

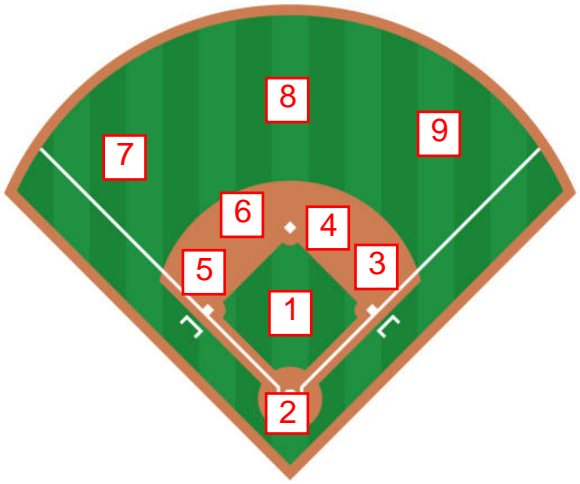

Can you identify the positions?

1. **Place #1 where the pitcher is located.**
2. **Place #2 where the catcher is located.**
3. **Place #3 where the first basemen plays.**
4. **Place #4 where the second basement plays.**
5. **Place #5 where the third basemen plays.**
6. **Place #6 where the shortstop plays.**
7. **Place #7 where the left fielder plays.**
8. **Place #8 where the centerfield plays.**
9. **Place #9 where the right fielder plays.**

Where Do These Teams Call Home?

There are 30 teams in the Major Leagues. They are split into the National and American Leagues with 15 teams in each. Each league is further divided into the Central, East, and West Divisions. Below are just some of the teams that play in one of these leagues. Do you know where these teams call home? Write the name of their home city next to each team listed below.

1. **Marlins** MIAMI
2. **Braves** ATLANTA
3. **Dodgers** LOS ANGELES
4. **Phillies** PHILADELPHIA
5. **Nationals** WASHINGTON
6. **Cubs** CHICAGO
7. **Orioles** BALTIMORE
8. **Red Sox** BOSTON
9. **Brewers** MILWAUKEE
10. **Yankees** NEW YORK
11. **Rays** TAMPA BAY
12. **Pirates** PITTSBURGH
13. **Angels** LOS ANGELES
14. **Cardinals** ST.LOUIS